Count money – pence

1

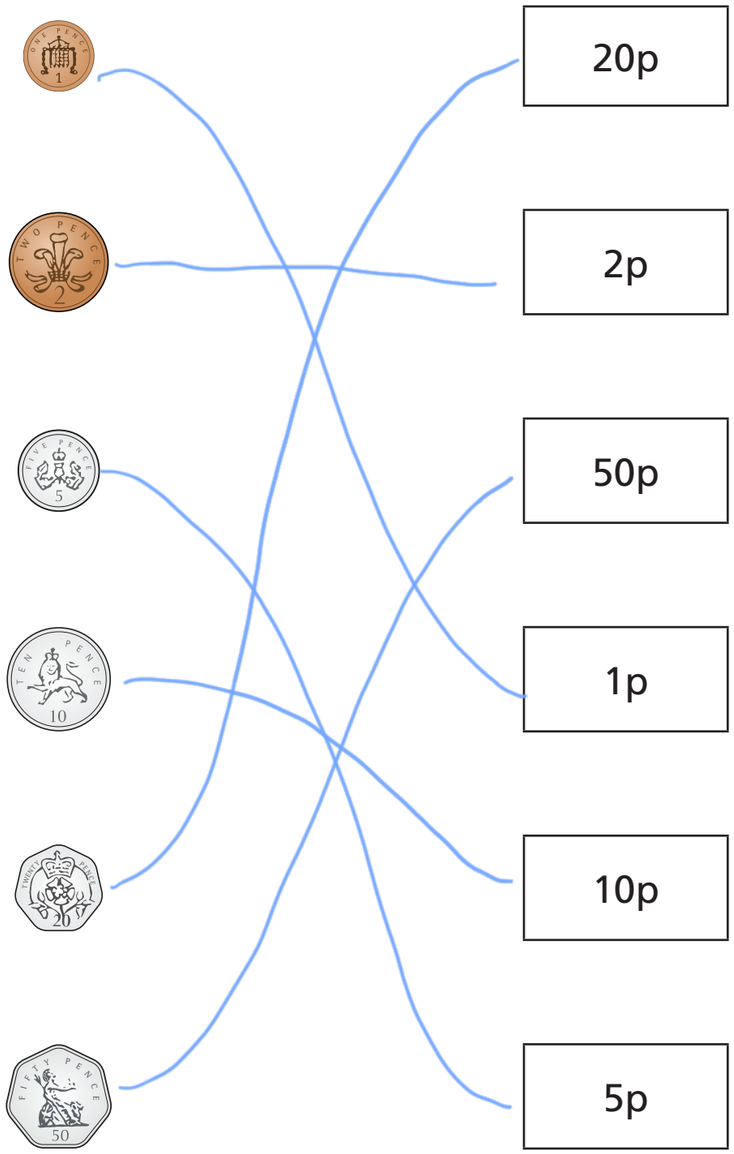

Match the coin to its value.

2 How much money is there?

a) 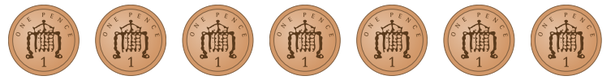 7p

b) 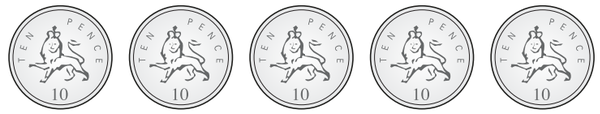 50p

c) 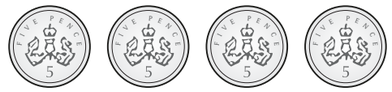 20p

d) 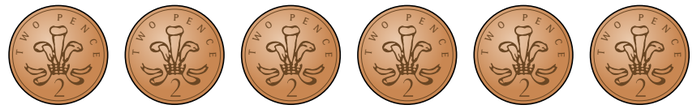 12p

e) 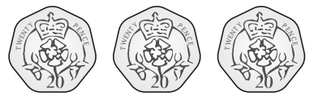 60p

3 How much money is there?

a) 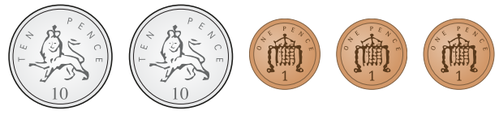 23p

b) 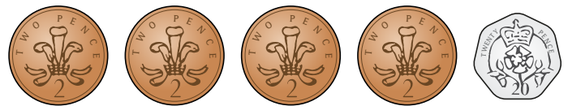 28p

c) 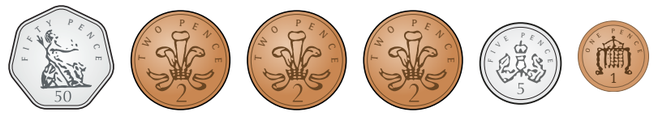 62p

© White Rose Maths 2019

4

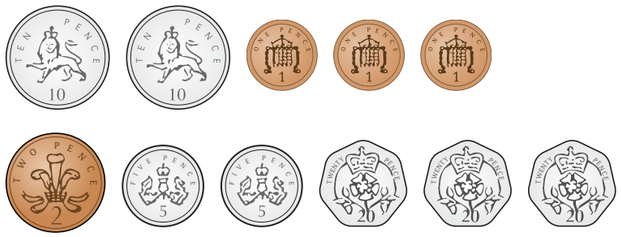

Dexter has this money.

How much money does Dexter have? 95p

5 Write <, > or = to compare the money.

a) 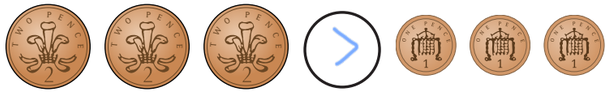

b) 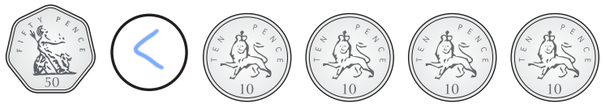

c) 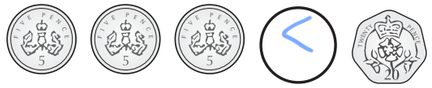

d) 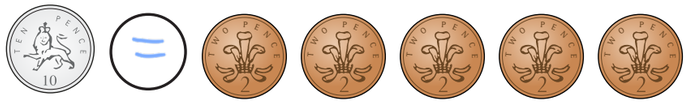

6 Annie has this money.

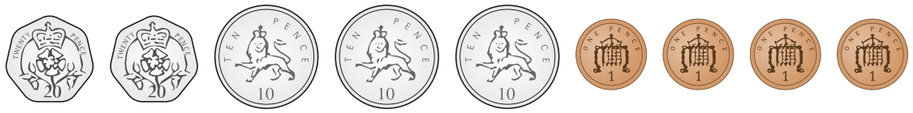

Tommy has this money.

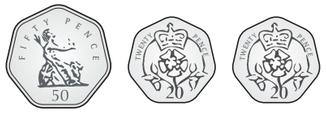

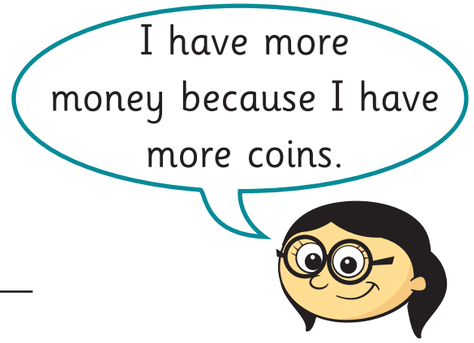

Is Annie correct? No

How do you know?

7

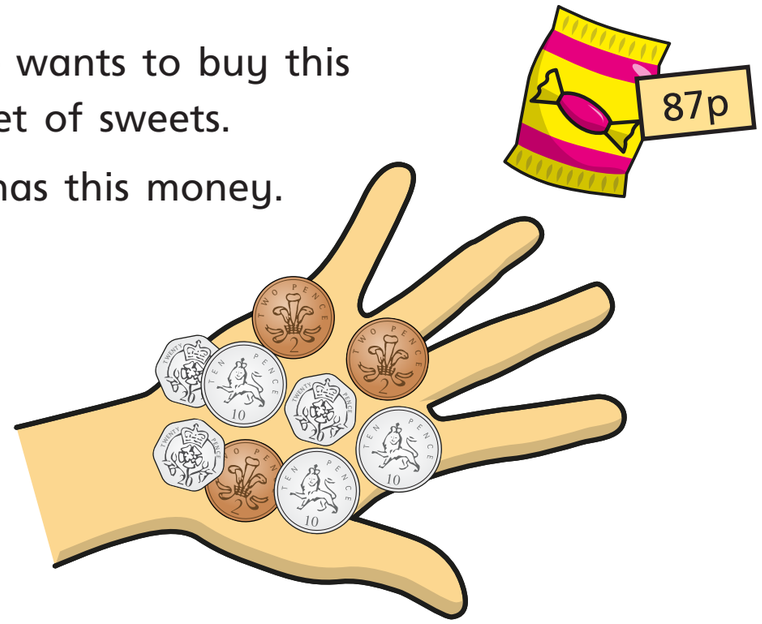

Rosie wants to buy this packet of sweets.

She has this money.

Does Rosie have enough money? Yes

© White Rose Maths 2019